Approche du nombre et calcul

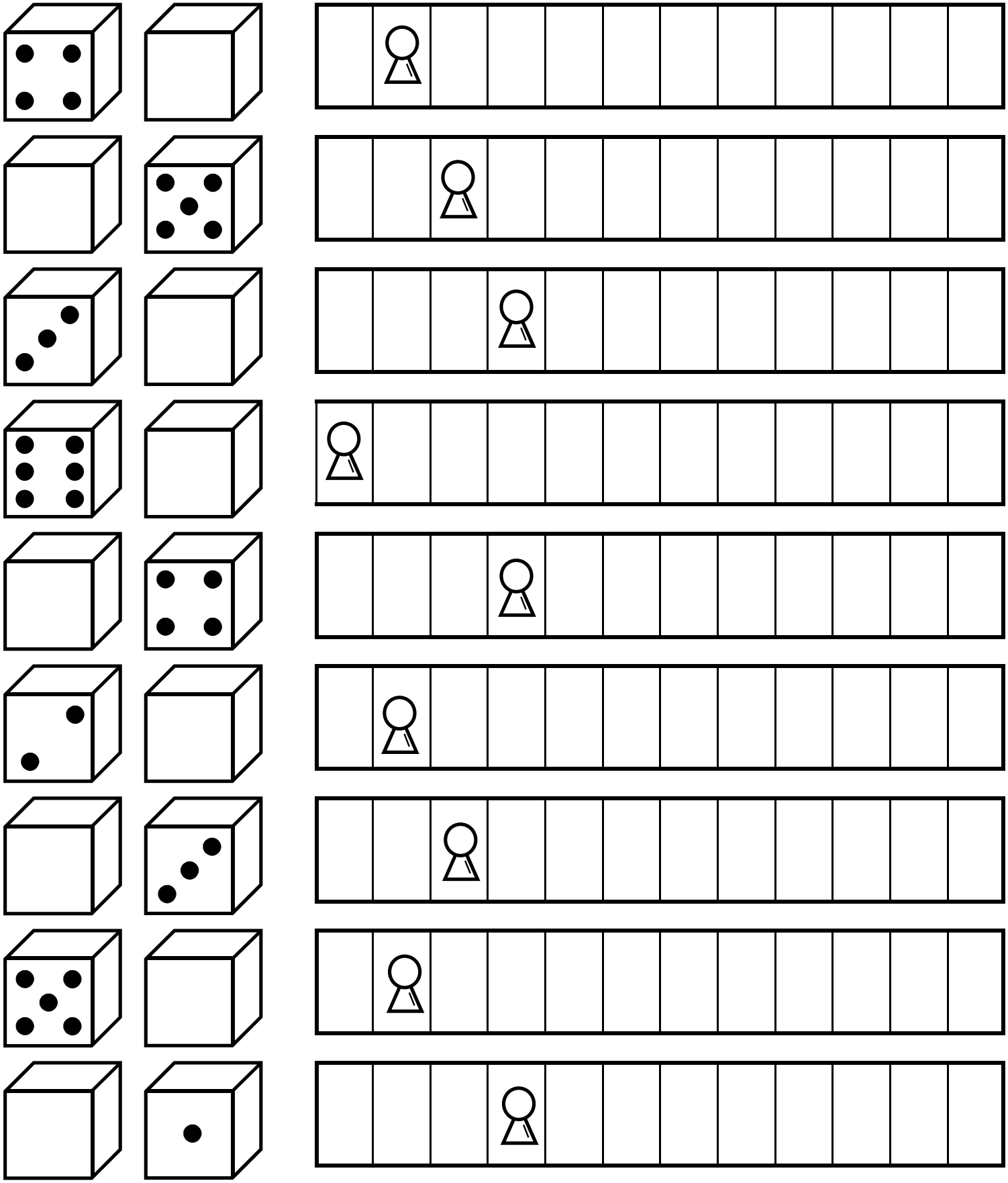

1 à 7

«Compte 7, marque le dé et colorie la case d'arrivée du pion. »

- **Utiliser la suite des nombres connus.**
- **Calculer une somme.**
- * **Comprendre et exécuter une consigne.**

Approche du nombre et calcul

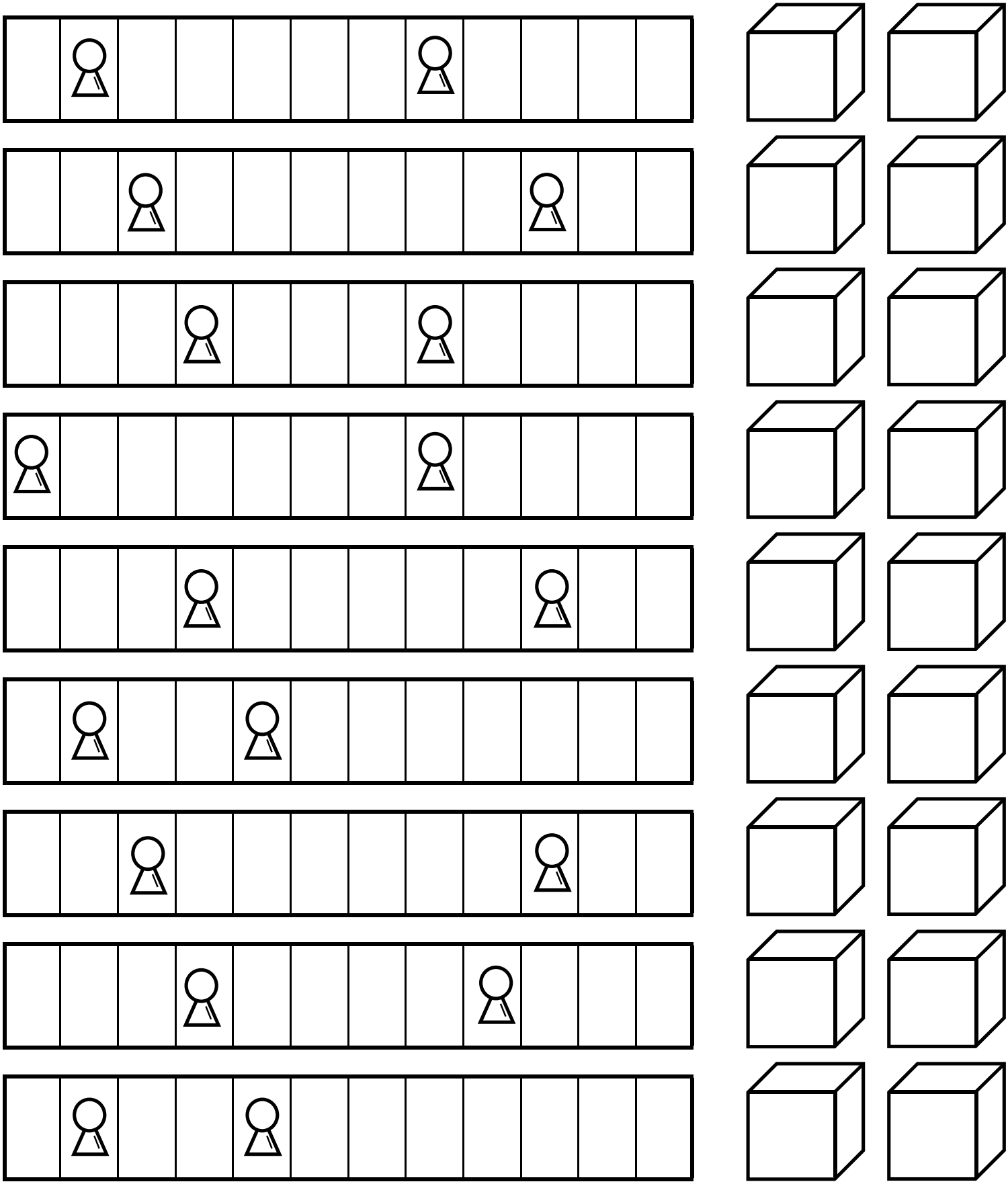

1 à 7

«Compte la différence de cases et dessine les dés qui ont pu sortir. »

- **Utiliser la suite des nombres connus.**
- **Calculer une somme.**
- * **Comprendre et exécuter une consigne.**